WHAT TIME IS IT?

Draw the hands on the clock to show the correct time.

It's three o'clock.

It's half past one.

It's quarter past five.

It's ten past six.

It's eight o'clock.

It's five to eleven.

It's half past one.

It's twenty past seven.

It's quarter to eight.

It's nine o'clock.

It's twenty-five to two.

It's half past ten.

It's midday.

REMEMBER:

There are ...

24 hours in one day.

60 minutes in one hour.

60 seconds in one minute.

It's midnight.

© maestra Chiara