What's the time?

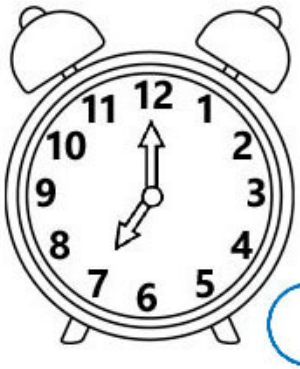

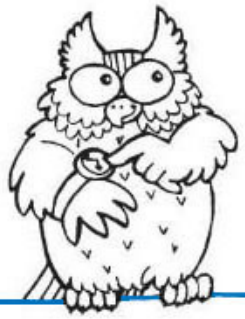

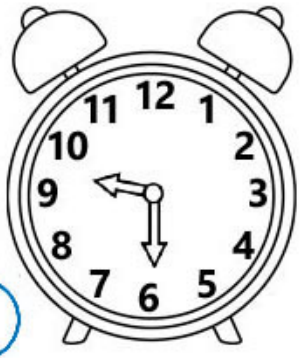

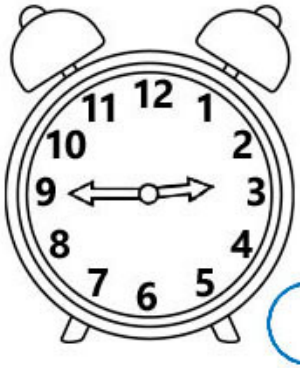

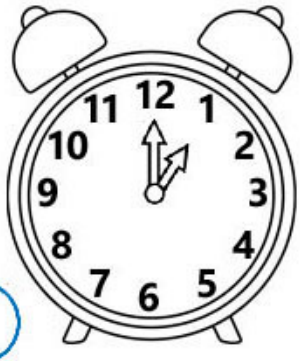

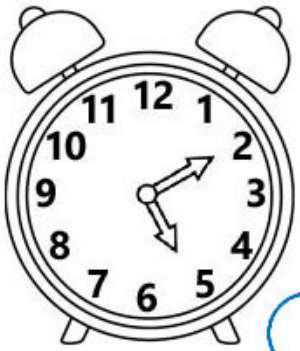

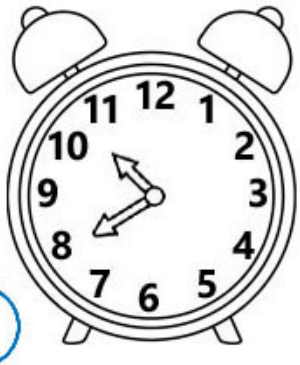

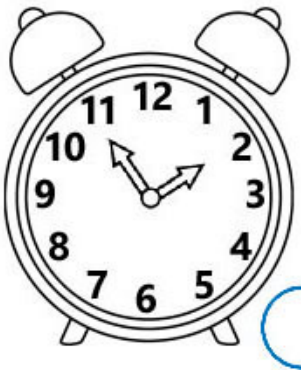

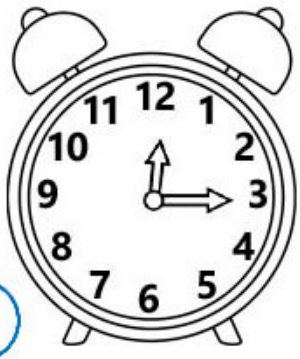

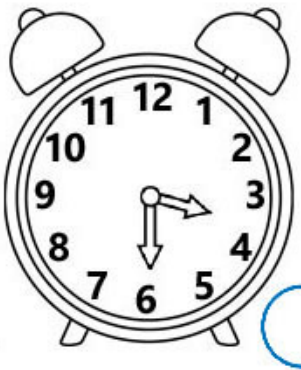

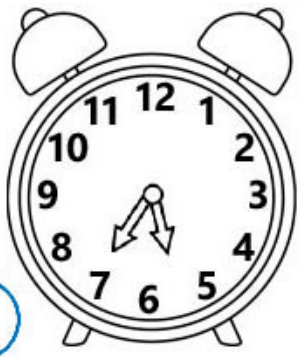

Match the times with the right clock.

1. It's one o'clock.
2. It's ten past five
3. It's half past nine.
4. It's quarter to three.
5. It's half past three.
6. It's twenty to eleven.
7. It's five to two.
8. It's quarter past twelve.
9. It's seven o'clock.
10. Its twenty-five to six.

© maestra Chiara